Hazel Class – Tuesday 31st March

Timetable
English
Maths – Capacity
Science – Spring is here.

Use your table you drew yesterday

Reasons For Helping	Reasons Against Helping

R

Pick your best reason for or against helping.

Write a speech to persuade the other animals your are right.

Can you use any facts from when we learnt about polar bears?

TIME FOR A BREAK

Maths

Revision Counting in 2s

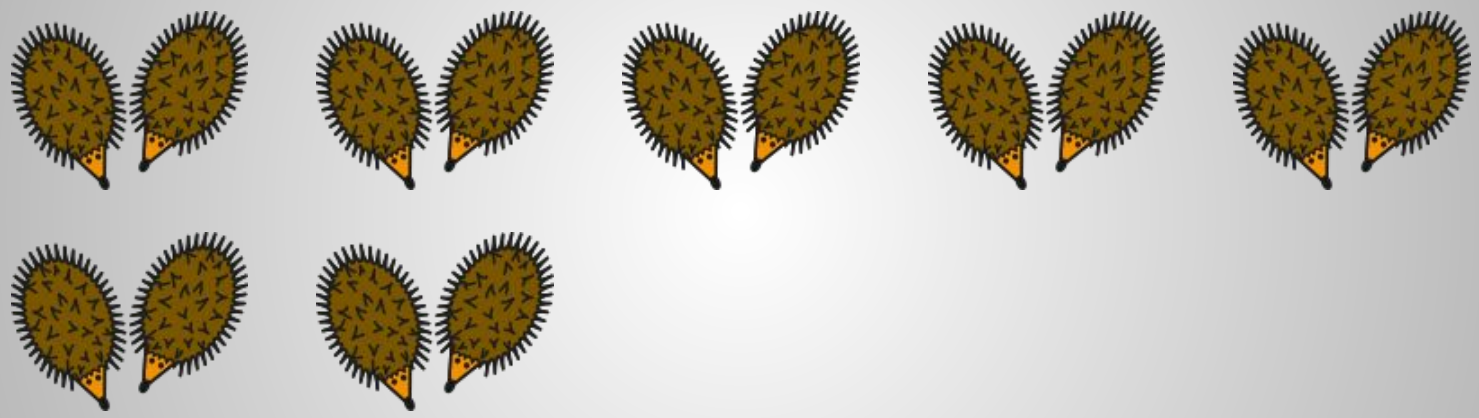

How many hedgehogs are there?
Count in groups of two.

five

© Crown Copyright 2019

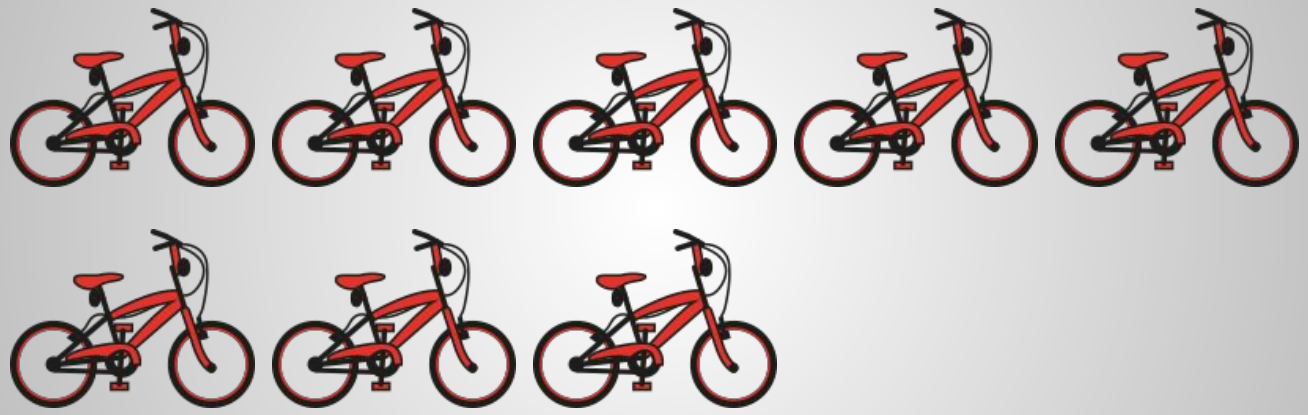

How many wheels are there?
Count in groups of two.

© Crown Copyright 2019

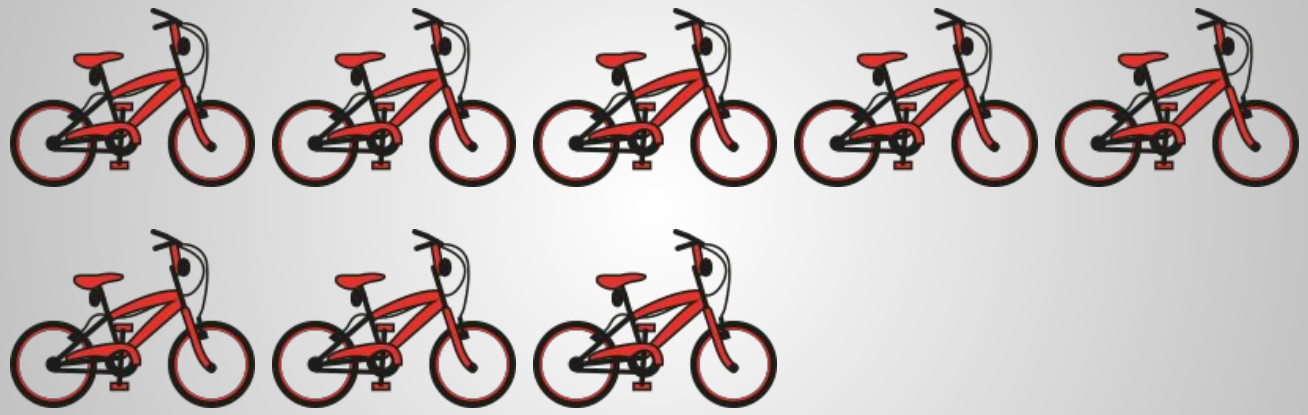

How many wheels are there?
Count in groups of two.

© Crown Copyright 2019

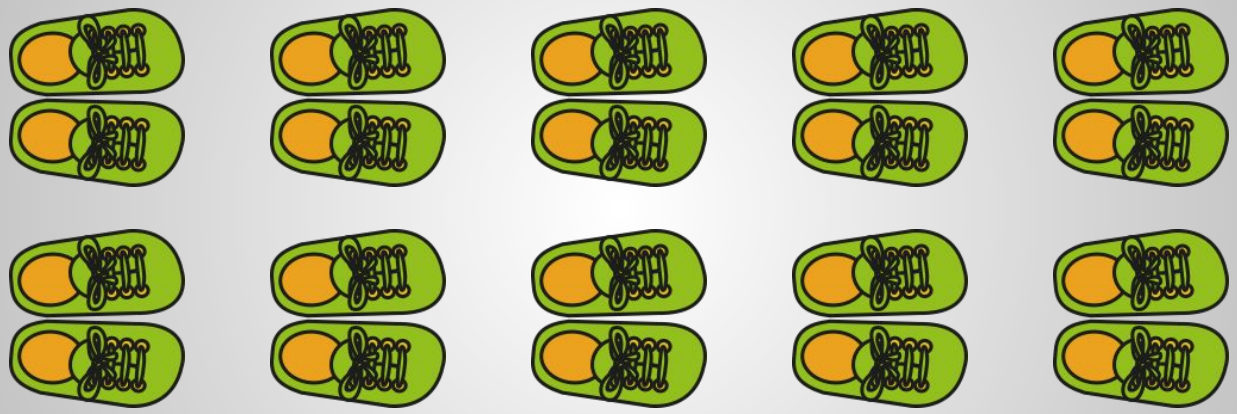

How many shoes are there?
Count in groups of two.

© Crown Copyright 2019

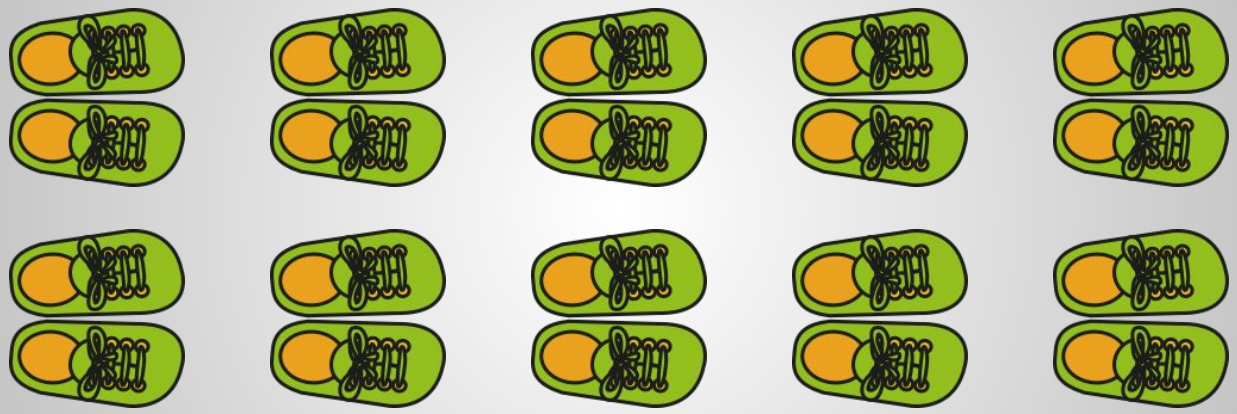

How many shoes are there?
Count in groups of two.

© Crown Copyright 2019

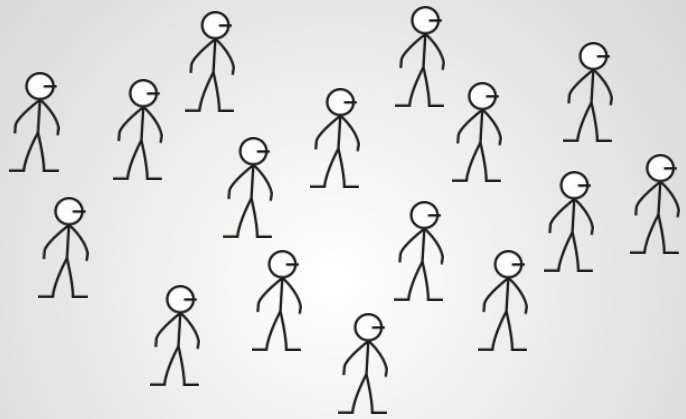

How many children are there?

© Crown Copyright 2019

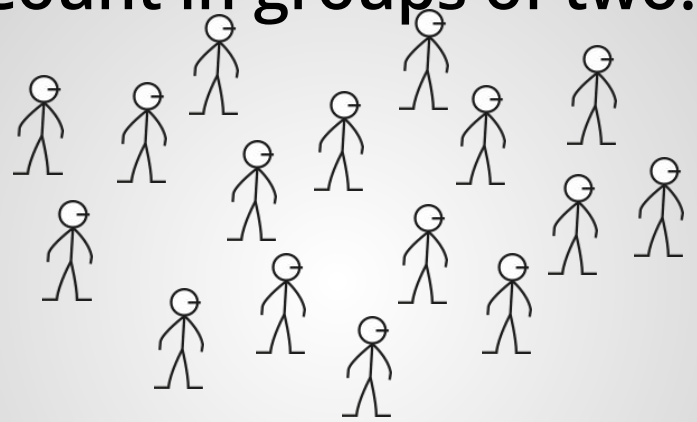

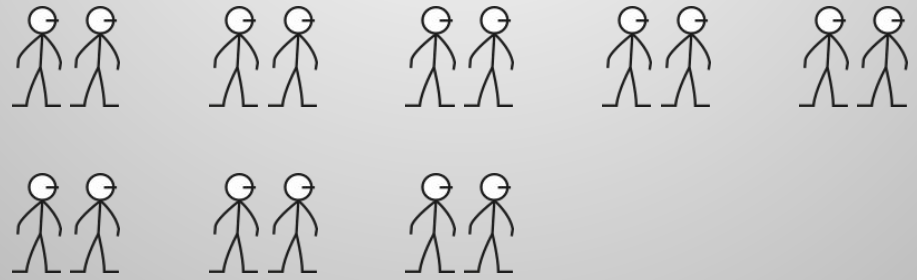

How many children are there?
Count in groups of two.

© Crown Copyright 2019

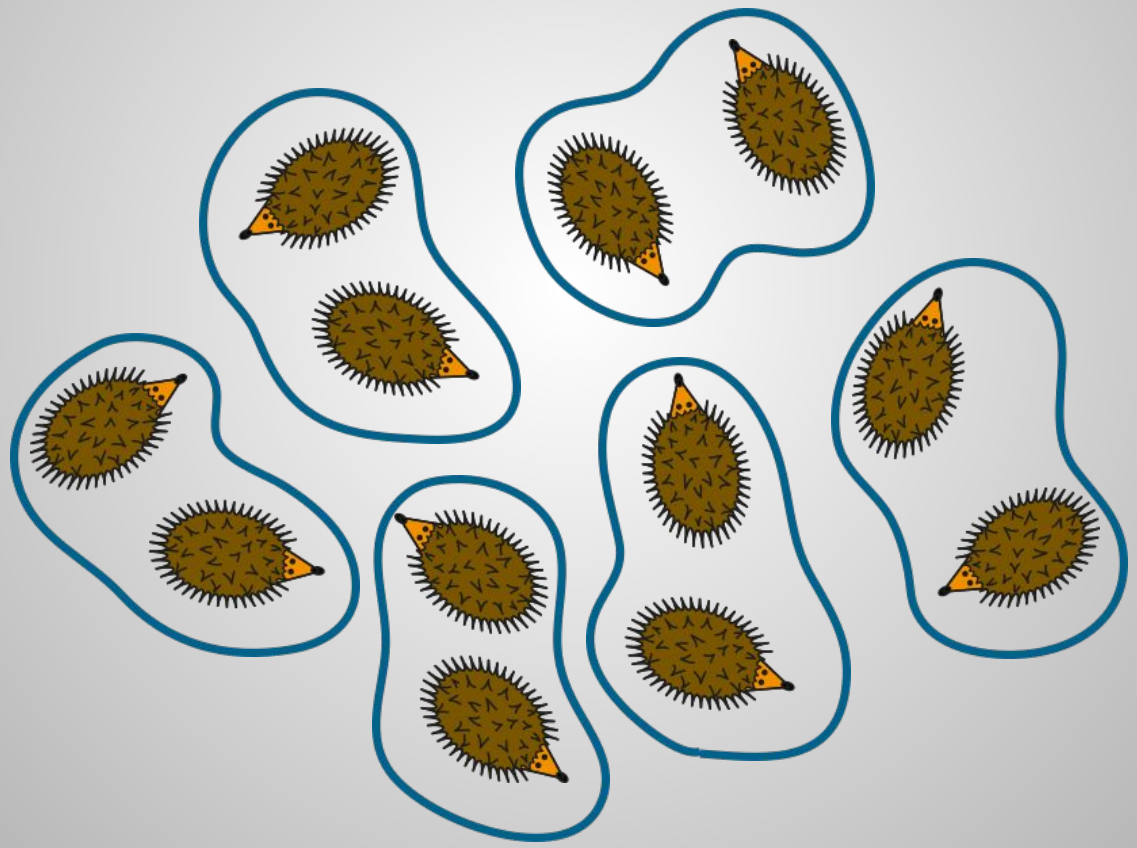

How many hedgehogs are there?

© Crown Copyright 2019

TIME FOR A BREAK

Science

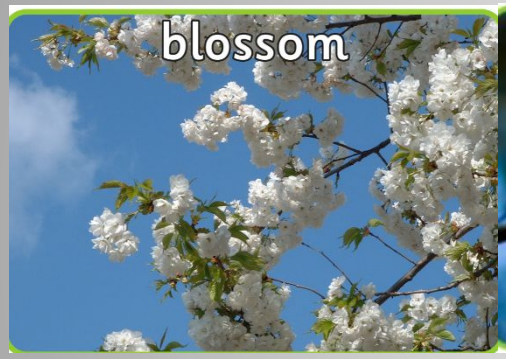

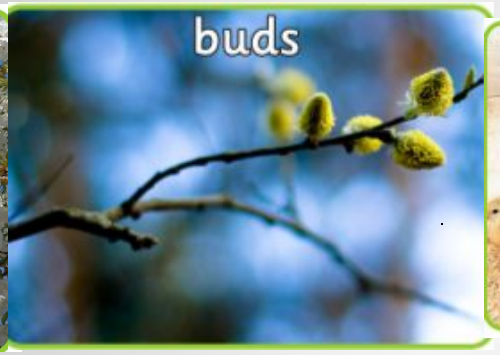

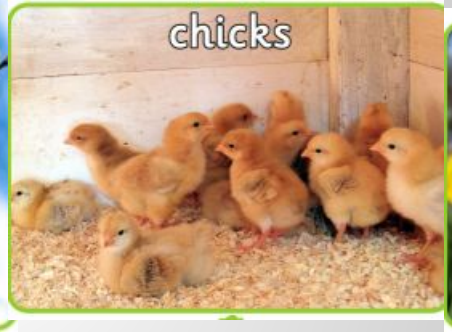

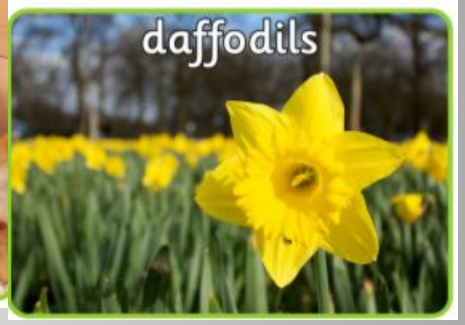

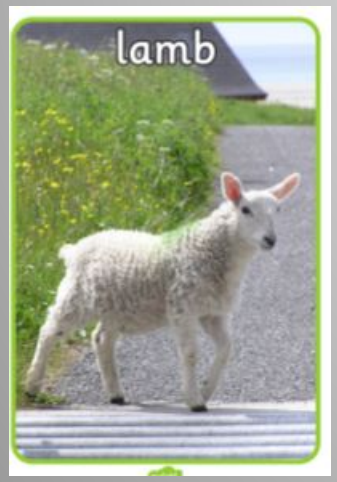

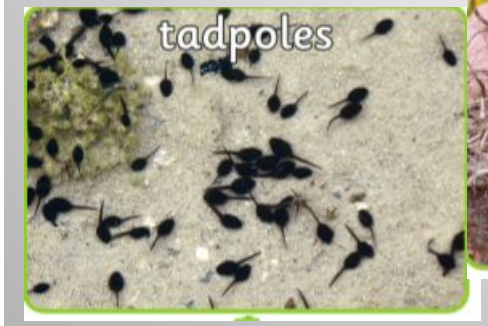

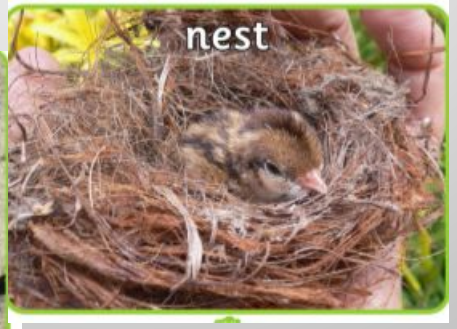

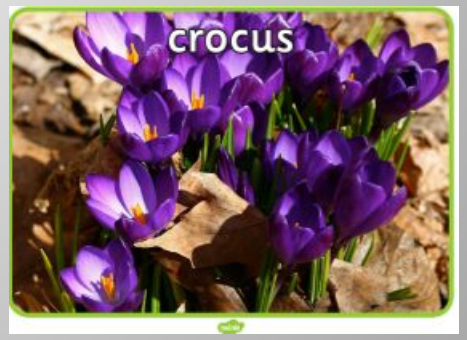

Signs of Spring – Look at these photos. Can you draw or photograph signs of spring