comparemysupermarket | Search... | Sign in | Register | View Basket

Baked Beans (4 x 410g)		Mixed Weight Eggs (6)		Bananas (4)		Packet of Biscuits (400G)		Bag of Sugar (2kg)	
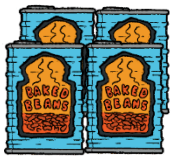		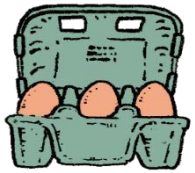		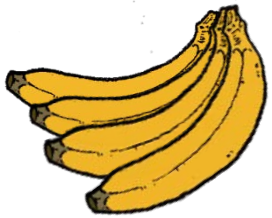		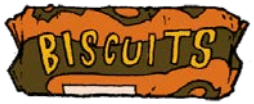		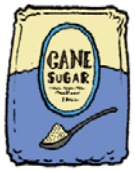	
Savewell	£2.49	Savewell	£1.12	Savewell	£2.19	Savewell	£3.04	Savewell	£1.08
Cutcosts	£2.52	Cutcosts	£1.05	Cutcosts	£2.21	Cutcosts	£2.99	Cutcosts	£1.11
Spendless	£2.47	Spendless	£1.14	Spendless	£2.18	Spendless	£2.95	Spendless	£1.09
Lowcost	£2.48	Lowcost	£1.09	Lowcost	£2.17	Lowcost	£3.00	Lowcost	£1.10
Thrifty's	£2.50	Thrifty's	£1.10	Thrifty's	£2.20	Thrifty's	£2.98	Thrifty's	£1.08

Bag of Red Apples (6)		Nacho Crisps (6 x25g)		Baguette (400g)		Spaghetti (500g)		Orange Juice (6 x 200ml)	
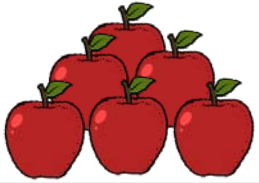		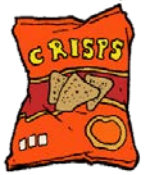		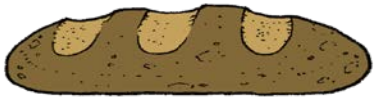		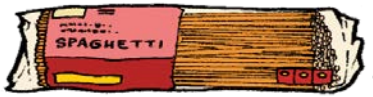		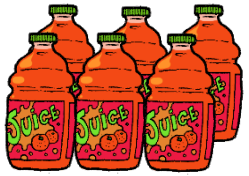	
Savewell	£1.38	Savewell	£1.76	Savewell	£1.32	Savewell	£1.61	Savewell	£2.02
Cutcosts	£1.43	Cutcosts	£1.78	Cutcosts	£1.30	Cutcosts	£1.57	Cutcosts	£2.04
Spendless	£1.41	Spendless	£1.81	Spendless	£1.31	Spendless	£1.58	Spendless	£2.03
Lowcost	£1.42	Lowcost	£1.79	Lowcost	£1.34	Lowcost	£1.60	Lowcost	£2.05
Thrifty's	£1.39	Thrifty's	£1.80	Thrifty's	£1.33	Thrifty's	£1.59	Thrifty's	£2.06

CLASSROOM Secrets
© Classroom Secrets Limited 2017

classroomsecrets.com

Shopping on a Budget – Brainbox

Like this? Find more differentiated Mathematics resources here.

Shopping on a Budget

The family are on a tight budget. You have been given the task of shopping for the food items below. You need to spend as little money as possible. Calculate how much the shopping will cost at each store.

Shopping List	Savewell	Cutcosts	Spendless	Lowcost	Thrifty's
2 multipacks of beans	_____	_____	_____	_____	_____
2 boxes of eggs	_____	_____	_____	_____	_____
2 bags of bananas	_____	_____	_____	_____	_____
3 packets of biscuits	_____	_____	_____	_____	_____
2 bags of sugar	_____	_____	_____	_____	_____
2 bags of apples	_____	_____	_____	_____	_____
4 multipacks of crisps	_____	_____	_____	_____	_____
3 baguettes	_____	_____	_____	_____	_____
4 packets of spaghetti	_____	_____	_____	_____	_____
3 multipacks of juice	_____	_____	_____	_____	_____
Total Cost	_____	_____	_____	_____	_____

At which store can you buy your items for the LEAST amount of money? _____

At which store can you buy your items for the MOST amount of money? _____

What is the difference in cost between these two stores? _____

If you shop at Cutcosts, how much change would you get back from £50? _____

How much would ONE 200ml bottle of orange juice cost at Cutcosts? _____

How much would ONE banana cost at Thrifty's? _____

If a packet of biscuits and a bag of sugar costs £4.06 altogether, which store did you buy them from? _____

You buy 2 bags of apples and a baguette from Cutcosts and pay with a £5 note. Is it correct to expect 82p change? _____

Like this? Find more differentiated Mathematics resources here.

CLASSROOM Secrets

© Classroom Secrets Limited 2017

Shopping on a Budget

The family are on a tight budget. You have been given the task of shopping for the food items below. You need to spend as little money as possible. Calculate how much the shopping will cost at each store.

Shopping List	Savewell	Cutcosts	Spendless	Lowcost	Thrifty's
2 multipacks of beans	£4.98	£5.04	£4.94	£4.96	£5.00
2 boxes of eggs	£2.24	£2.10	£2.28	£2.18	£2.20
2 bags of bananas	£4.38	£4.42	£4.36	£4.34	£4.40
3 packets of biscuits	£9.12	£8.97	£8.85	£9.00	£8.94
2 bags of sugar	£2.16	£2.22	£2.18	£2.20	£2.16
2 bags of apples	£2.76	£2.86	£2.82	£2.84	£2.78
4 multipacks of crisps	£7.04	£7.12	£7.24	£7.16	£7.20
3 baguettes	£3.96	£3.90	£3.93	£4.02	£3.99
4 packets of spaghetti	£6.44	£6.28	£6.32	£6.40	£6.36
3 multipacks of juice	£6.06	£6.12	£6.09	£6.15	£6.18
Total Cost	£49.14	£49.03	£49.01	£49.25	£49.21

At which store can you buy your items for the LEAST amount of money? Spendless

At which store can you buy your items for the MOST amount of money? Lowcost

What is the difference in cost between these two stores? 24p

If you shop at Cutcosts, how much change would you get back from £50? 97p

How much would ONE 200ml bottle of orange juice cost at Cutcosts? 34p

How much would ONE banana cost at Thrifty's? 55p

If a packet of biscuits and a bag of sugar costs £4.06 altogether, which store did you buy them from? Thrifty's

You buy 2 bags of apples and a baguette from Cutcosts and pay with a £5 note. Is it correct to expect 82p change? No, 84p change.

Like this? Find more differentiated Mathematics resources here.

CLASSROOM Secrets

© Classroom Secrets Limited 2017