Hazel Class – Week from Monday 18th May

Timetable This week all the work for the week is on one powerpoint.

English - Exciting Vocabulary

Maths – Position and direction

Topic - Japan roundup.

Phonics and handwriting.

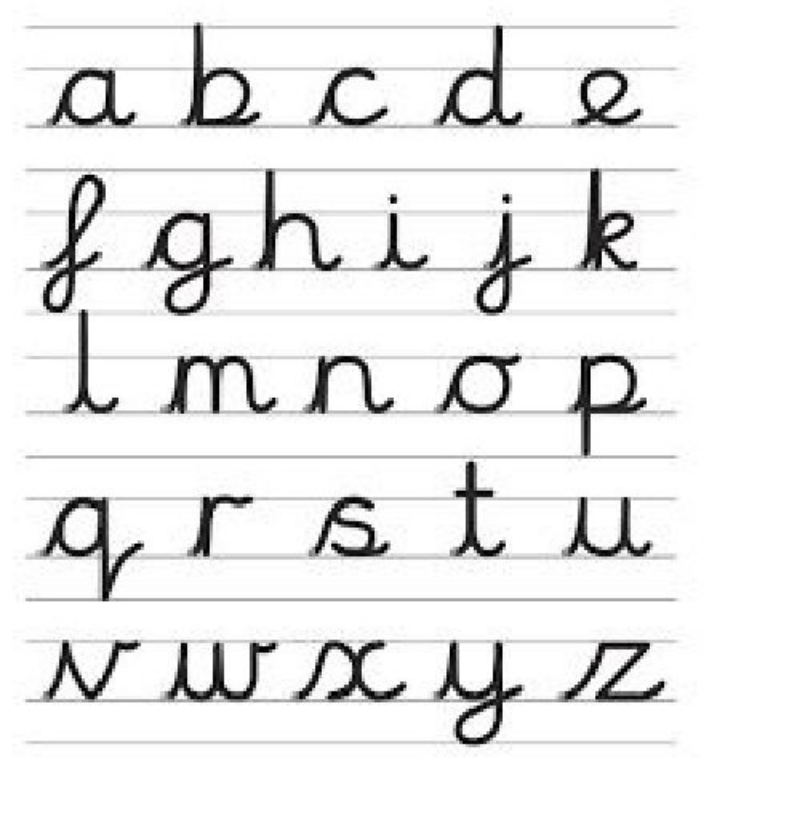

Monday we are revising the sound 'ey' as in key and money.
Can you write these 3 words in sentences?
donkey
valley
turkey.
What other words can you Remember with the ey sound

Phonics and handwriting.

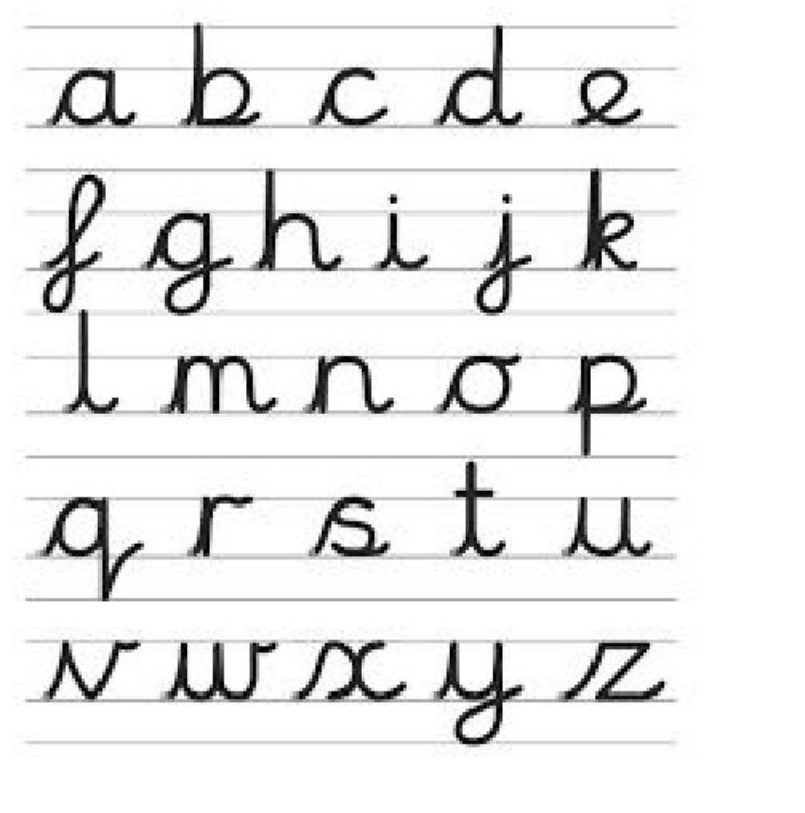

Tuesday we are revising the sound 'qu' as in quiz and quack.
Can you write these 3 words in sentences?
queen
quick
quiet
What other words can you Remember with the qu sound

Phonics and handwriting.

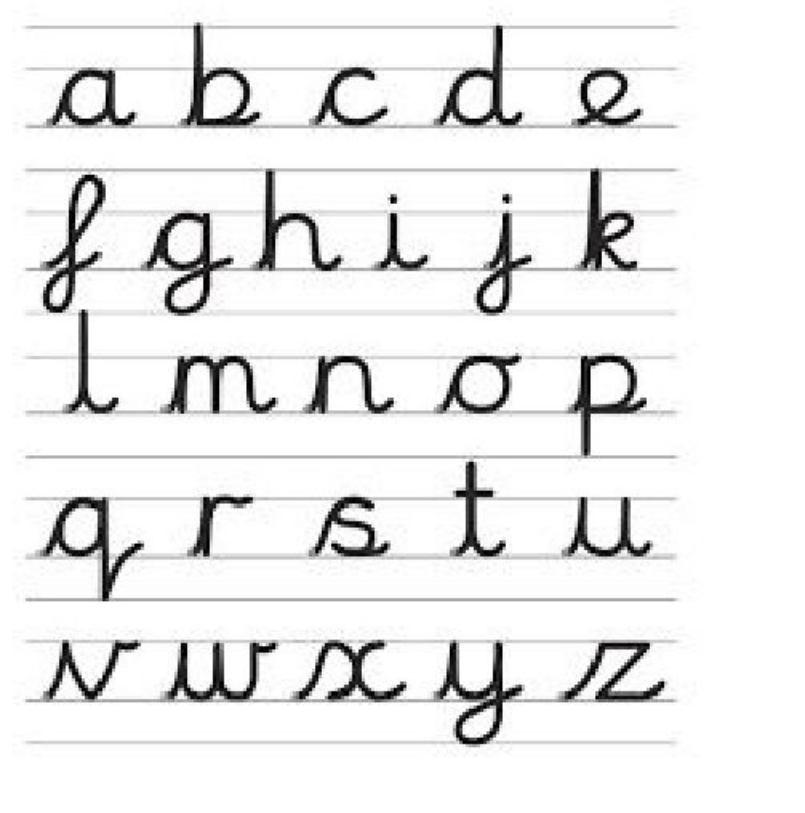

Wednesday we are revising the sound 'ch' as in chip and chop .
Can you write these 3 words in sentences?
change
chin
church
What other words can you Remember with the ch sound

Phonics and handwriting.

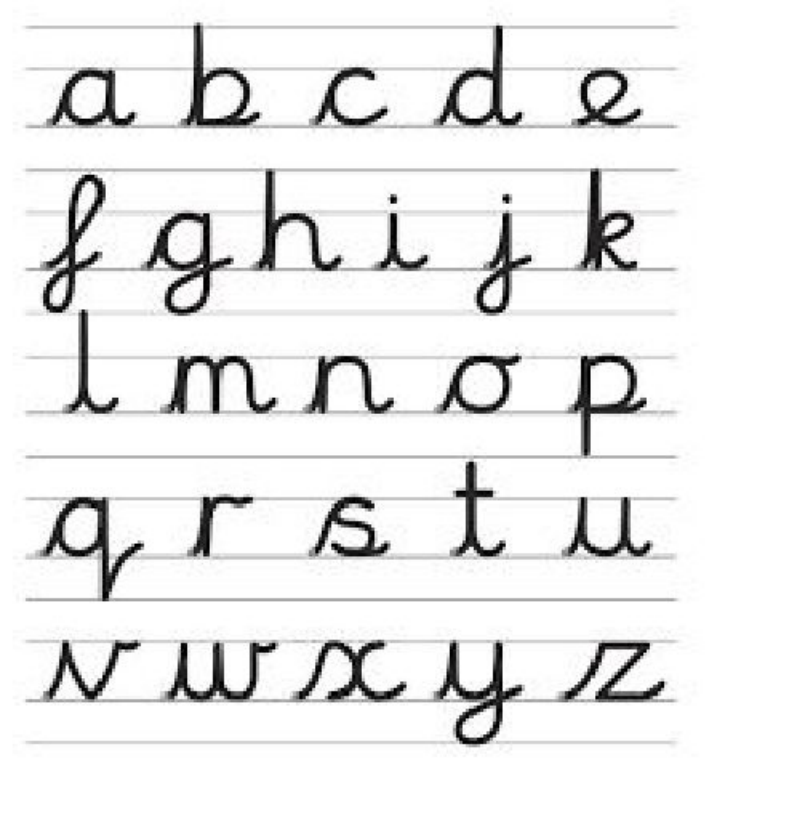

Thursday we are revising the sound 'th' as in path and thumb .
Can you write these 3 words in sentences?
birthday
bath
this
What other words can you Remember with the th sound

Phonics and handwriting.

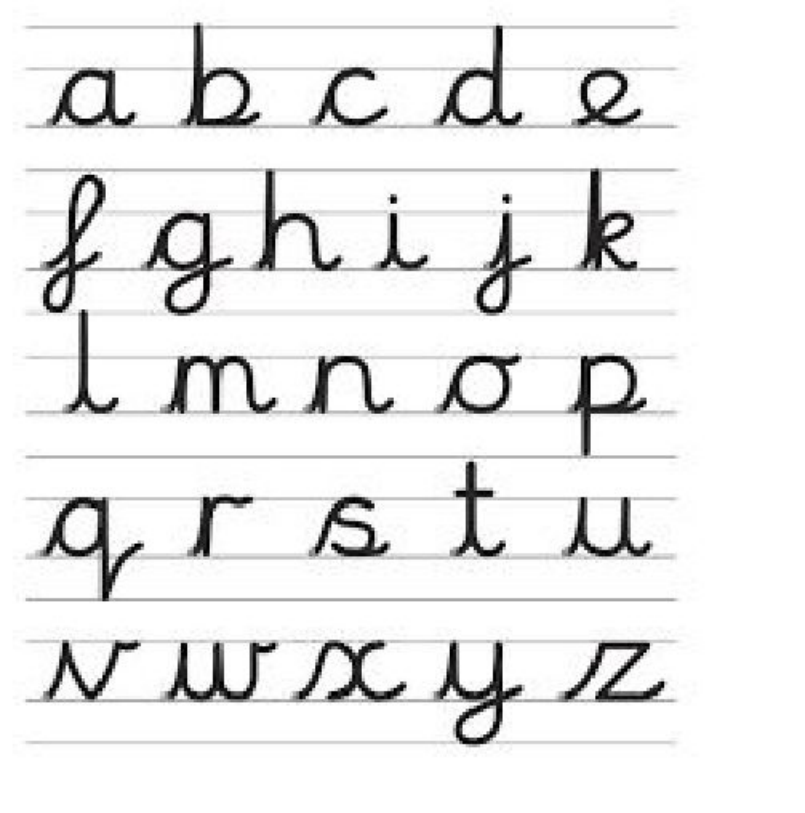

Friday we are revising the sound 'sh' as in hush and shout.

Can you write these 3 words in sentences?

shell

fisherman

ship

What other words can you Remember with the sh sound

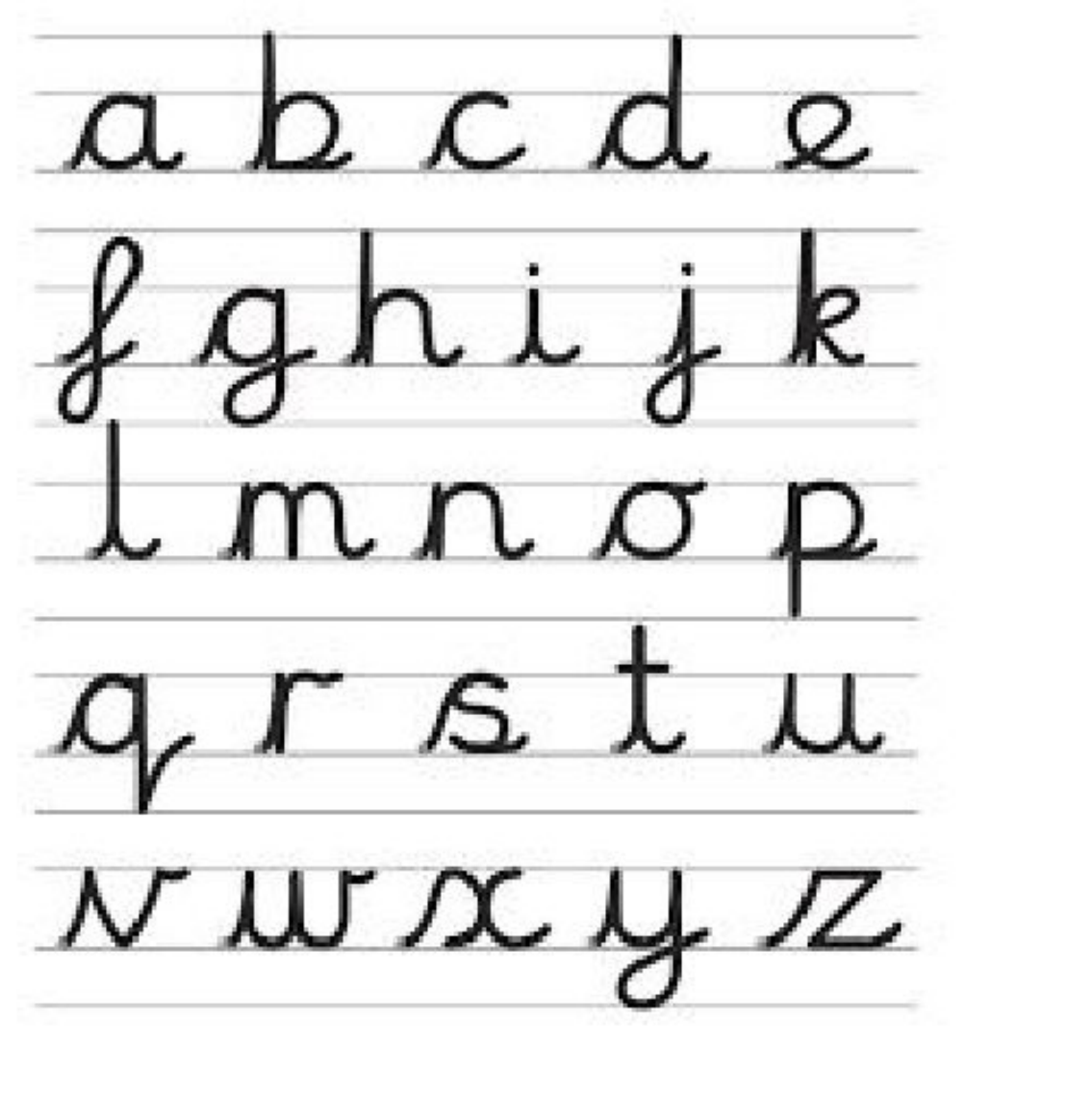

You may want to use this letter join sheet to remind you of small letters.

Vocabulary- The words we use.

When we use great vocabulary it makes our writing much more interesting.

Monday- Words for said

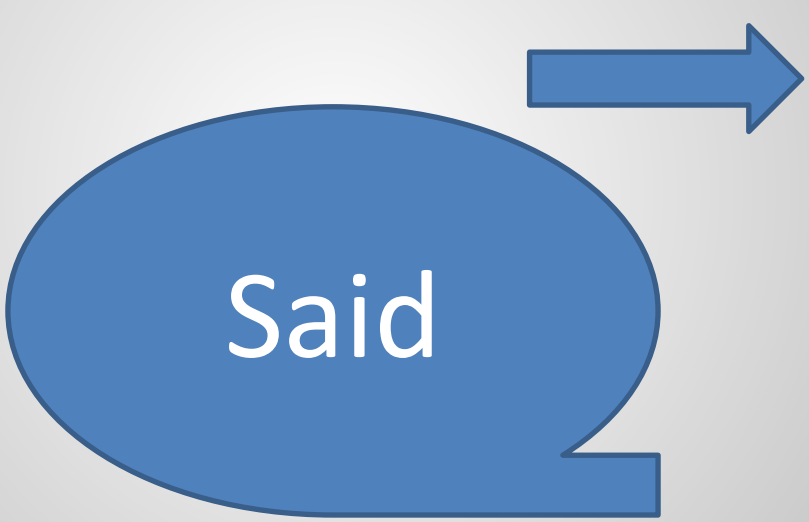

Whispered

How many different words can you use for said? Can you say a sentence with each of your words in. You must say it in that way, so if the word is whispered you have to whisper it.

Tuesday - Synonyms

Synonyms are words which have the same or similar meaning.
Eg instead of saying ‘my house’ I might say ‘my home’. House and home are synonyms.

LINK IT

Synonym Bingo

List 3, 6 or 9 synonyms for the word ‘friend’.

A friend is someone that you like to spend time with.

‘Amir is a great friend because he always helps me when I’m stuck.’

LINK IT

Synonym Bingo

List 3, 6 or 9 synonyms for the word ‘unkind’.

To be unkind means to behave in a way that is <u>not</u> kind or friendly.

‘It makes me feel sad when I see people being unkind.’

Wednesday-Vocabulary Quiz 1

Part 1: Define it

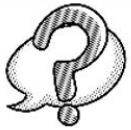

a. What does the word **here** mean? Circle **one**.

use your ears	*in this place*

b. Circle the word that means *someone you like*.

friend	**she**

c. Tick ✓ the sentence that means **once**.

It happens a lot.	*It happens only one time.*

Part 2: Use it

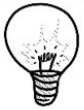

a. Tick ✓ the sentence which uses the word **my** correctly.

I lost my book.	*They did not help my.*

b. Tick ✓ the word that would make the sentence correct.
Please _____ away.

goes	**go**

c. Which word would make the sentence make sense?
I forgot what he _____ yesterday.

said	**says**

Part 3: Link it

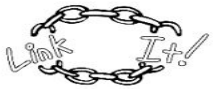

a. Circle the word that means the same as **pull**.

day	*drag*

b. Circle the word that means the same as **put**.

place	*take*

c. Circle the word meaning opposite to **love**.

hate	*ham*

Thursday

Use your reading book.

Can you read it and change a word in each sentence that you can, so that it still means the same thing?

Ask someone else in your home to do the same.

Can you work out the original sentences (you can say which word is the new one)

Friday

Fill a box with random objects. Without letting anyone know what's in the box, can you describe it using great vocabulary. Can they guess what you are describing?

TIME FOR A BREAK

Maths

Position and Direction

Monday Describing turns.

Can you stand and turn around until you are in the same place you started? This is called a full turn.

Can you just turn half way round? If you turn halfway left or halfway right will you be in the same position?

Can you do a quarter turn?
(That's half way to a half turn).
If you turn quarter left or quarter right will you be in the same position?

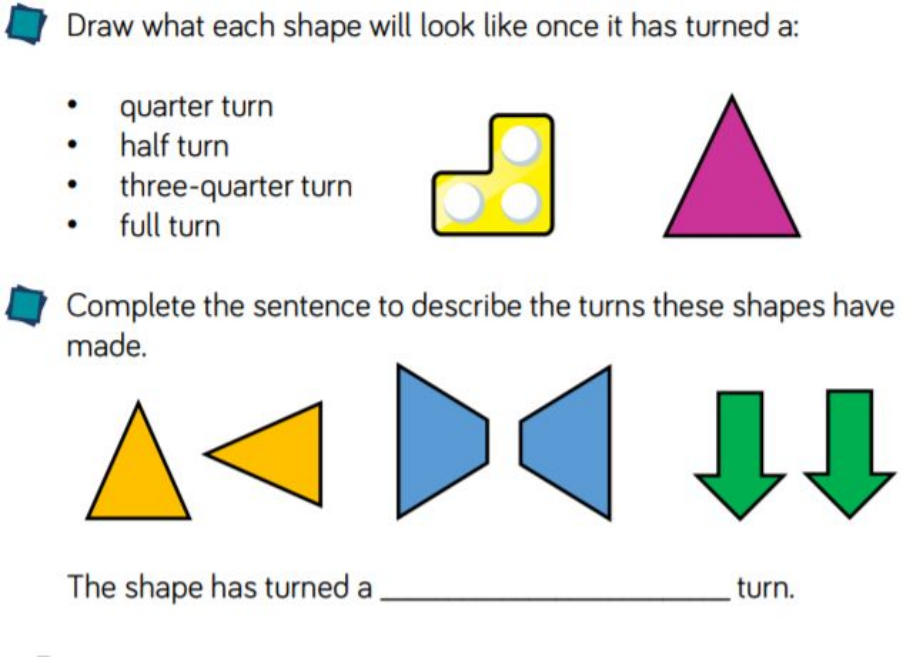
Draw what each shape will look like once it has turned a:

- quarter turn
- half turn
- three-quarter turn
- full turn

Complete the sentence to describe the turns these shapes have made.

The shape has turned a _____ turn.

Monday Extra Problems

Are these statements correct?
Is there more than one answer?
Explain how you know.

The shape has made a quarter turn.

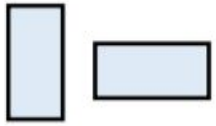

The shape has made a half turn.

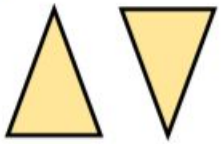

The shape has made a three-quarter turn.

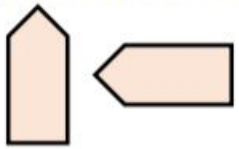

Alex turns her number shape and it finishes facing this direction.

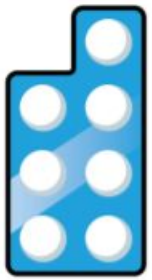

What direction could it have started facing?

What turn could it have made?

A half turn.

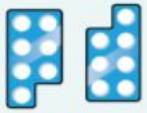

A quarter turn

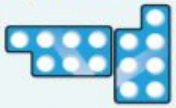

A whole turn

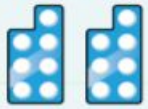

A quarter turn

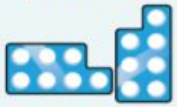

A three-quarter turn

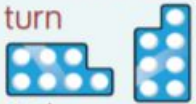

A three-quarter turn

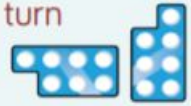

Tuesday describing turns.

Hide some objects around your garden or house.
Direct someone to find them using the words, forwards, backwards, straight on, quarter turn, half turn, left and right.

Tuesday Extra tasks.

Use a grid to move a bot to different places. Use the words 'left', 'right', 'forwards' and 'backwards' to describe the movements.

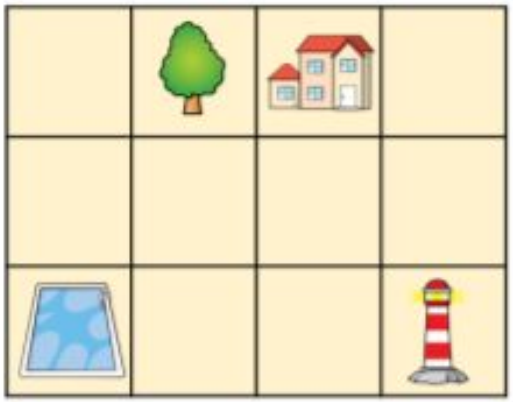

Complete the sentences using 'left' and 'right' to describe the position of the coins.

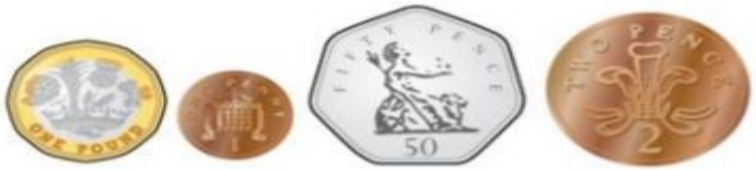

The £1 coin is to the _____ of the 1p coin.
The 50p coin is to the _____ of the 1p coin.
The 2p coin is to the _____ of the 50p coin.

Wednesday – Describe position

Look around you and fill in the following box:

In front of me	Behind me	To the left of me	To the right of me

Use objects in your classroom or outside area to complete the sentences. Use the words: 'top', 'middle', 'bottom', 'above' and 'below' to describe the position.

The _____ is above _____.

The _____ is below _____.

In between _____ and _____ is _____.

Above _____ is _____ and _____.

There is nothing between _____ and _____.

Use 5 cubes to build a tower.

- Start with a yellow cube.
- Place a blue cube on top of the yellow cube.
- Place a white cube below the yellow cube.
- Place a red cube on the top of the tower.
- Place the green cube in between the yellow and white cube.

You can use lego if you don't have cubes

Thursday – Problem Solving

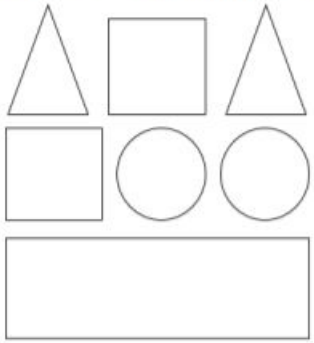

Use the clues to colour the shapes.

- The circle in the middle is blue.
- The circle on the right is red.
- The shape up from the right circle is green.
- The shape down from the circles is green.
- The square to the left of the green triangle is red.
- The four-sided shape up from the rectangle is blue.
- The triangle on the left is red.

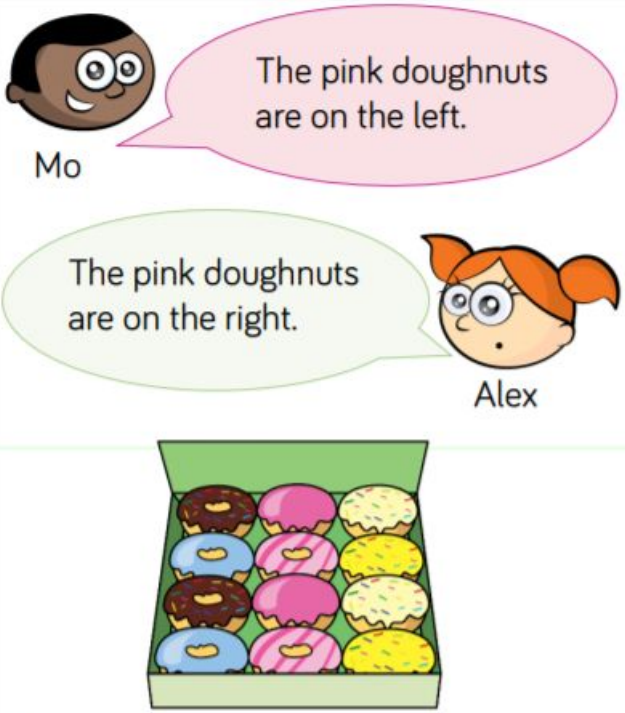

Who is correct?
Explain how you know.

Thursday – Problem Solving

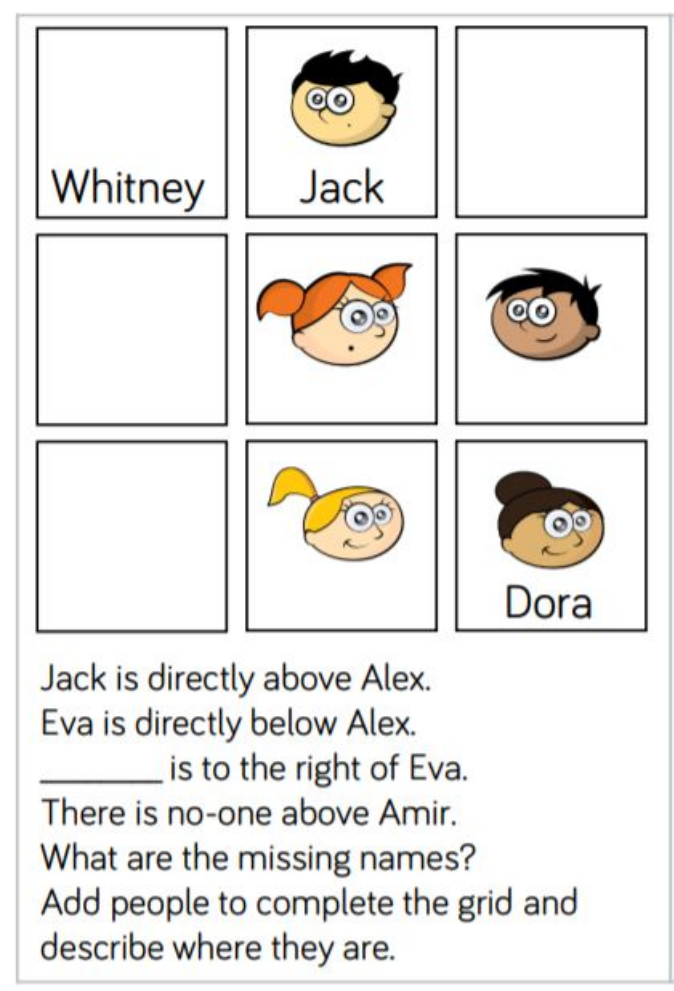

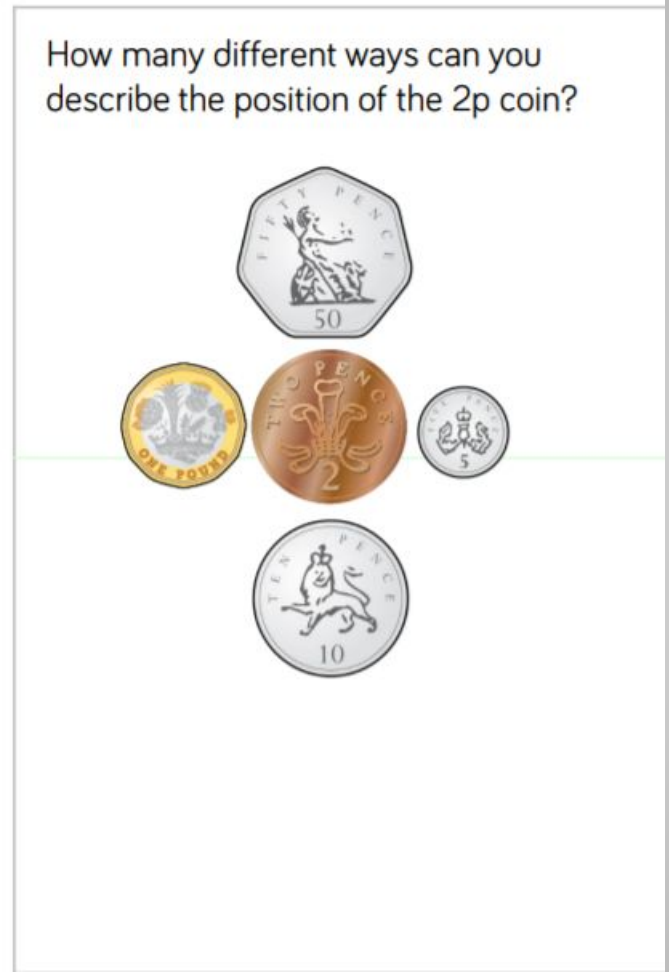

Friday Fun

Design a pirate treasure map.
Put on some trees.
A pond.
A dinosaur.
……and a few more things.

Now decide where the treasure is going to be buried.

Can you write directions to the treasure using the language you have used this week?

TIME FOR A BREAK

Topic - Japan

This week is our Japan round up week.

Was there something you wanted to learn about but didn't have time?

Was there something you wanted to find out that wasn't in the topic?

This is your very own No Plan Week where you decide what you want to learn about Japan

Below is a suggested list of activities to choose from,

- Research what animals are native to Japan. Draw and label some pictures.
- The Japanese make cars and electronic items do you have anything Japanese in your house?

- Make a presentation of everything you've learnt about Japan. It could be in the form of a poster, leaflet or a film.

- Learn some Karate moves

- Write your own quiz about Japan.

- Write a diary of what a day in Japan would be like?

- Create a Bonsai tree (ask an adult first)

I can't wait to see how you round up your research and learning on Japan.