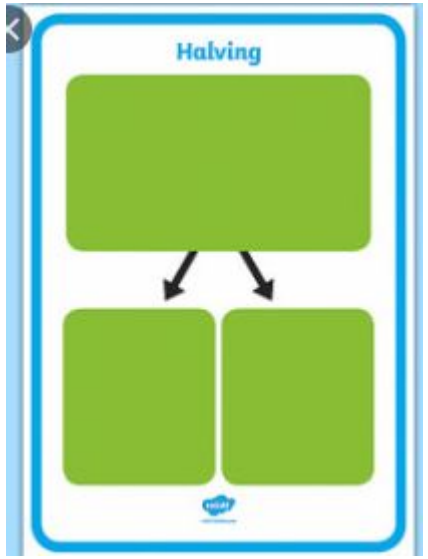

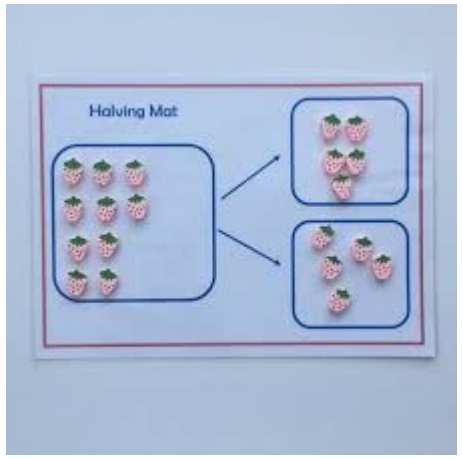

Reception Halving.

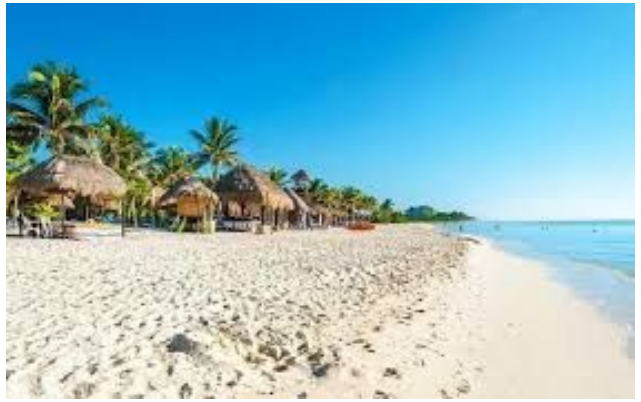

Can you have a go at having amounts. Remember when you half amounts both sides have to be equal. You will need to use eve numbers.

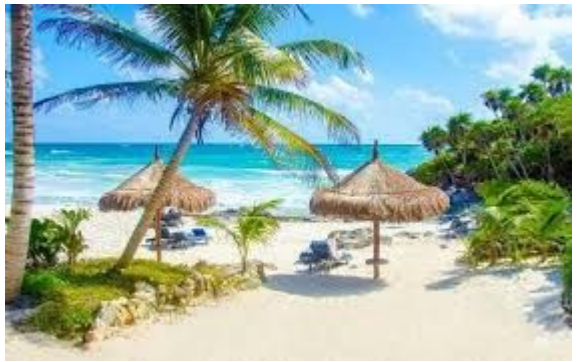

Mexico has some beautiful beaches. Can you draw/paint a picture of a beach you may have visited.

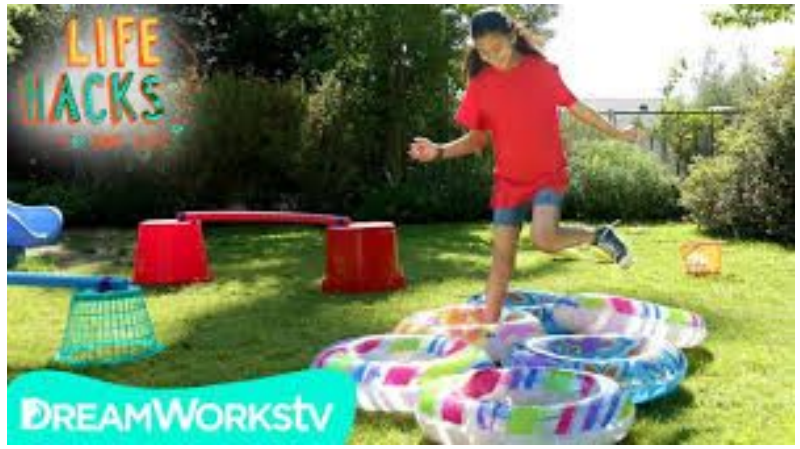

Can you label your picture with the features.

Maybe it has palm trees?

Can you create your own obstacle course. Time yourself to see how long it takes to complete. Can you do it faster the more you practise?

Phonics; Today we are revising tricky words. Can you read all of these words? Try using them in a sentence.

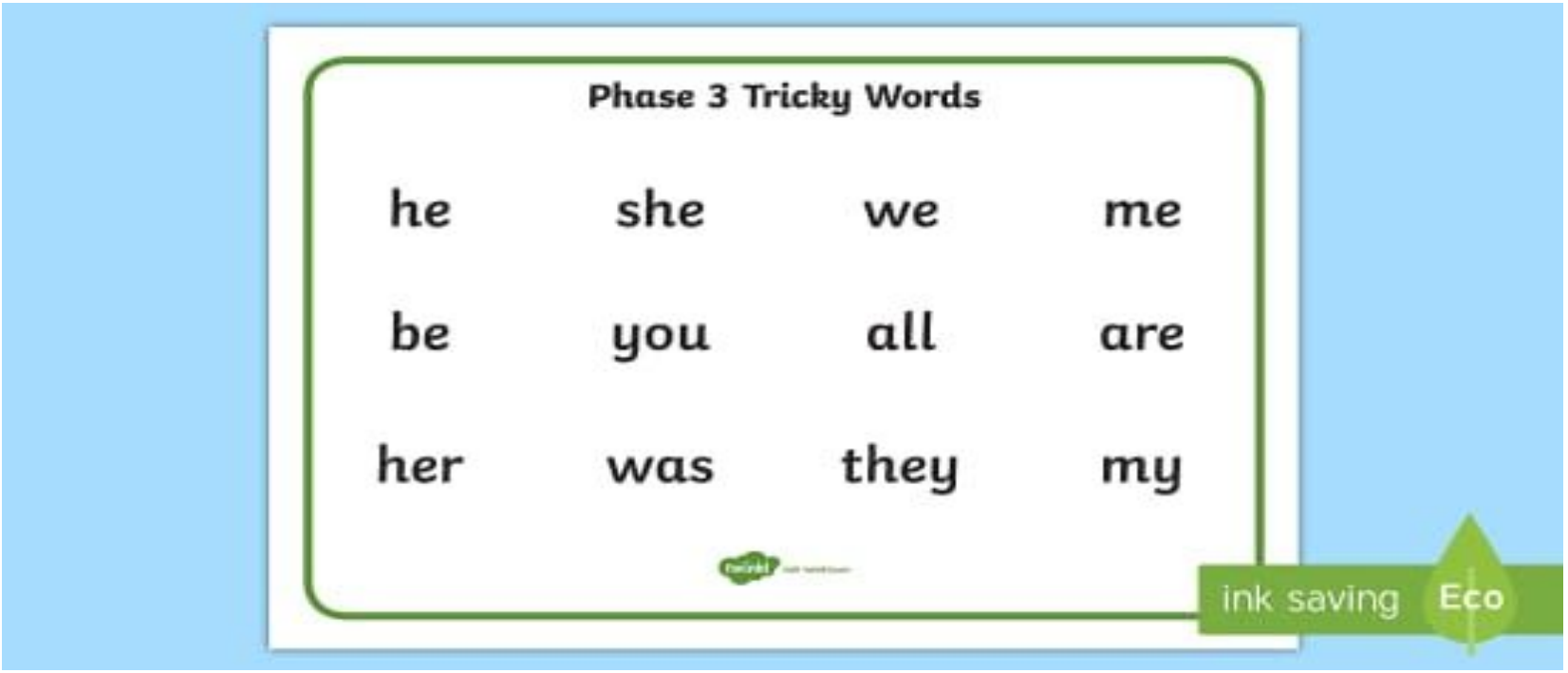

Remember to read everyday.

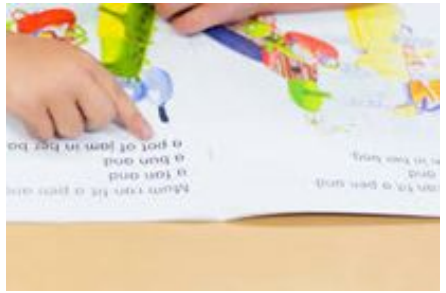

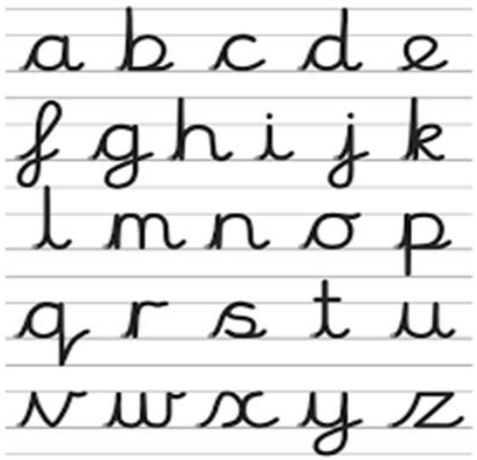

Can you practise forming letters?

Remember there are lots of games you can access on Phonics play for free at the moment to support phonics learning.
Username: **march20**
Password: **home**

https://new.phonicsplay.co.uk/

Spelling – can you sort these words under the correct heading?

Hard ‘g’ Sound

goat	cage	gate	get	glide
gem	page	dog	allergic	giant
green	grandma	gentle	frog	slug
drag	hedgehog	gerbil	great	jug
peg	golf	girl	gold	gone
goo	gel	goal	gym	gap
fog	gas	age	teenager	dig

Soft ‘g’ Sound

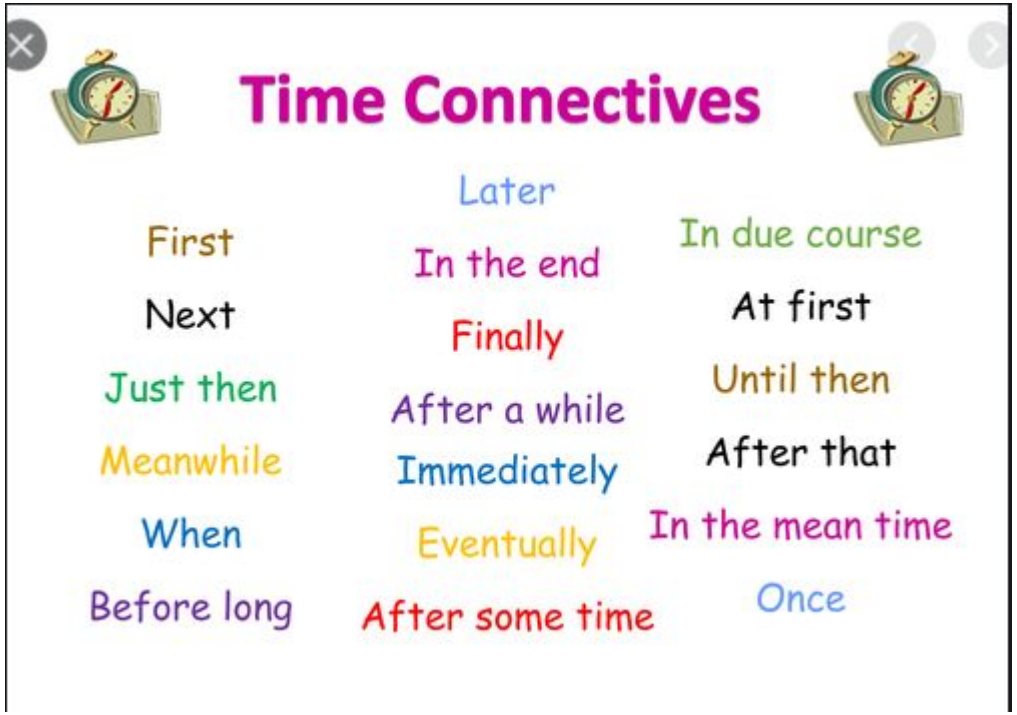

English – Using time connectives.

Last day revising time connectives today. Can you write about your day yesterday using a variety of time connectives?

First I woke up at 7 in the morning …

Mental Arithmetic – Doubling numbers. We will focus on this all week so you will be experts!

Double It!

4 in a Row

Roll a 6-sided dice. Double the number. Find the double on the game board and cover with a counter.

First player with 4 counters in a row wins!

2	6	4	8	4	2	10
10	8	12	12	6	8	8
4	12	6	2	10	10	4
6	2	8	6	12	2	6
12	10	12	4	10	6	4
8	2	6	8	4	2	2
12	10	4	12	4	10	8

Draw out this grid - Play with a partner. Roll a dice and double the number. Then cover it with a counter. The first player to get 4 in a row wins!

Maths - Equivalent Fractions

Fractions True or False?

Challenge Cards

twinkl

Fractions - True or False?

1. Three quarters ($\frac{3}{4}$) are bigger than a half ($\frac{1}{2}$).

True ☐

False ☐

Fractions - True or False?

2. Harry says "If you fold a square on the diagonal, it doesn't make halves or quarters."

True ☐

False ☐

Fractions - True or False?

3. $\frac{1}{3}$ of 12 is 4.

True ☐

False ☐

Fractions - True or False?

4. $\frac{3}{4}$ of 20 is 5.

True ☐

False ☐

Fractions - True or False?

5. $\frac{1}{2}$ of 20 = $\frac{1}{3}$ of 30.

True ☐

False ☐

Fractions - True or False?

6. Cutting a third ($\frac{1}{3}$) in half will give you quarters.

True ☐

False ☐

Fractions - True or False?

7. Grace has 12 sweets and eats a quarter of them. She has 9 left.

True ☐

False ☐

Fractions - True or False?

8. Nine thirds ($\frac{1}{3}$) makes 2 wholes.

True ☐

False ☐

Fractions - True or False?

9. Javid says "A quarter ($\frac{1}{4}$) must be bigger than a half ($\frac{1}{2}$) because 4 is bigger than 2."

True ☐

False ☐

Fractions - True or False?

10. 2 thirds = 3 quarters

True ☐

False ☐

Fractions - True or False?

11. $\frac{1}{4}$ of 28 is less than $\frac{1}{3}$ of 33.

True ☐

False ☐

Over the next 4 weeks, for your topic work, you are going to be completing a project about Mexico! Everyone in the school is doing the same project so that if you have siblings, then you can all do similar activities and teach each other things. Activities will be posted weekly with a particular focus (the first one is Climate and Geography)

Choose the activities you would most like to do and present them creatively! You can present your work however you like, for example, in the form of artwork, a scrapbook, a PowerPoint.

Suggested activities for Climate and Geography. (Please feel free to do your own if you would prefer.)

- Can you find Mexico on a map? What is its capital city? What Oceans does it have around it? Can you draw a map of Mexico and add the cities and oceans. Does Mexico have borders with any other countries?
- What does the flag of Mexico look like? Can you draw it? Does it have a meaning?
- Are there any mountains, volcanoes, rivers, lakes or deserts. Are there any famous landmarks? Can you research one and make a tourist information leaflet. Can you add pictures?
- What is the Climate like in Mexico? Does it have seasons? Are some parts of the country hotter than others? How does this compare to England?
- What is the Capital City of Mexico Like? How is it the same/different from London? What is its population? Can you write a postcard as if you are in Mexico's Capital telling a family member what it is like. You could talk about the temperature, how busy it is, what the buildings and shops are like.

- REMEMBER, you do not have to do all of these in a week, they are just ideas. Have fun.